King

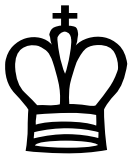

Name:

_____

—— WORKSHEET ——

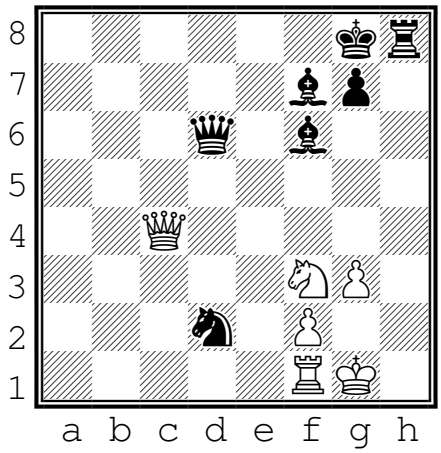

For every squares the white King can move to, place an "**X**"

For every squares the black King can move to, place an "**X**"

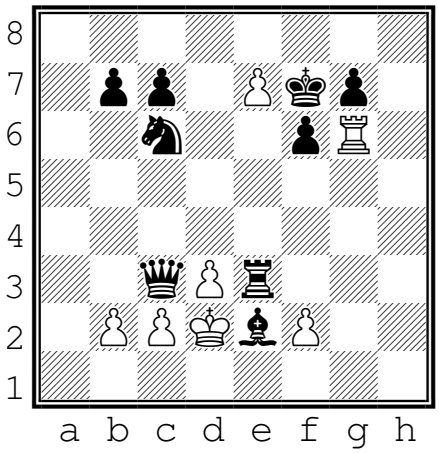

Circle every piece that the white King can capture.

Circle every piece that the black King can capture.

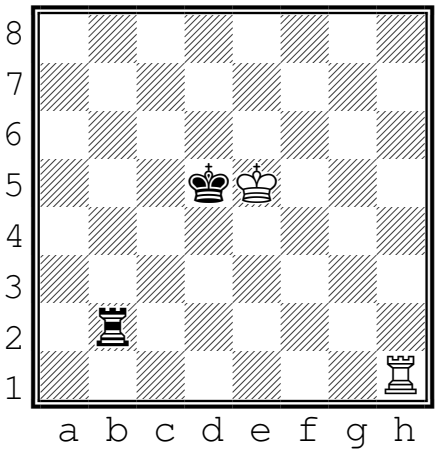

What is wrong with this position?

_____

_____

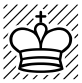

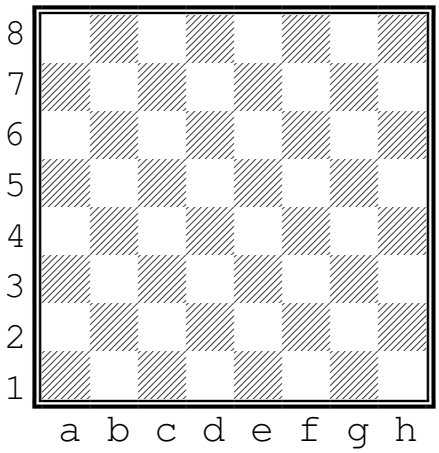

Indicate the starting position of the white king with a "**W**".

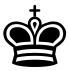

Indicate the starting position of the black king with a "**B**".